NAME _____ DATE _____

BUNDLE AND COUNT

Find out the correct values.

1.

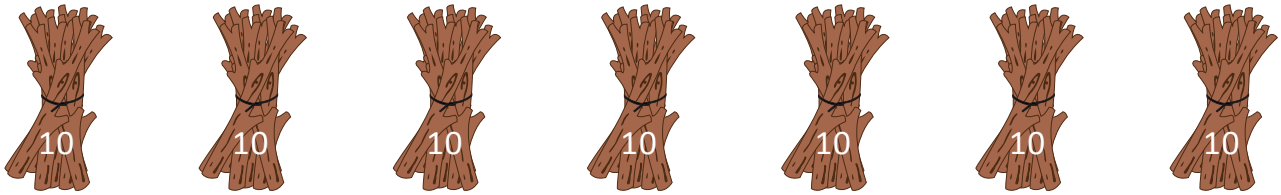

These are bundles of ten. If you put them together, which unit will you make?

a) One b) Ten c) Seventy d) Hundred { }

2.

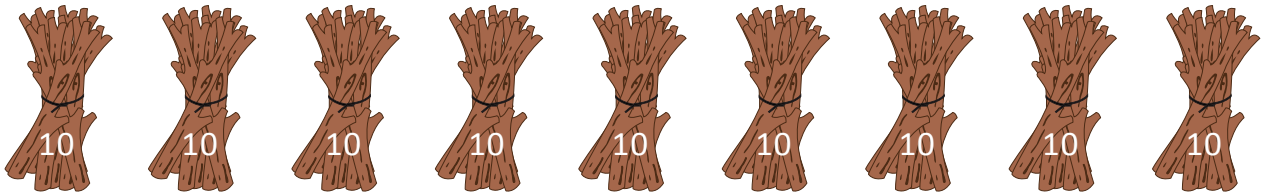

These are bundles of ten. If you put them together, which unit will you make?

a) One b) Ninety c) Hundred d) Ten { }

3.

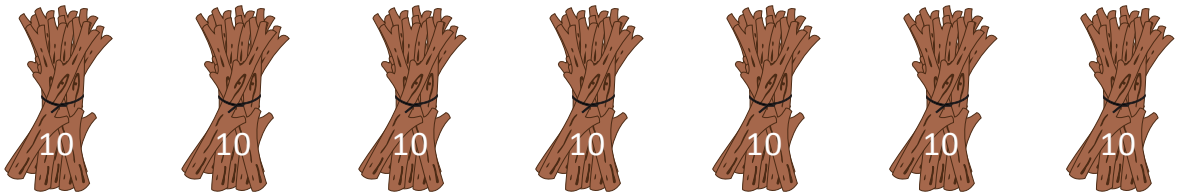

These are bundles of ten. If you put them together, which unit will you make?

a) Thirty b) Forty c) Seventy d) Twenty { }

4.

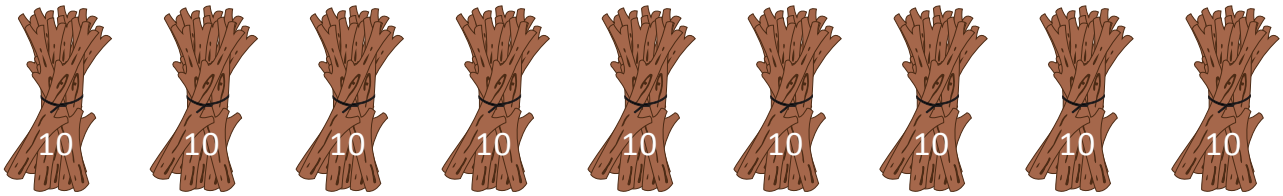

These are bundles of ten. If you put them together, which unit will you make?

a) Sixty b) Seventy c) Forty d) Ninety { }

edubuzzkids.com © 2015. All Rights Reserved.